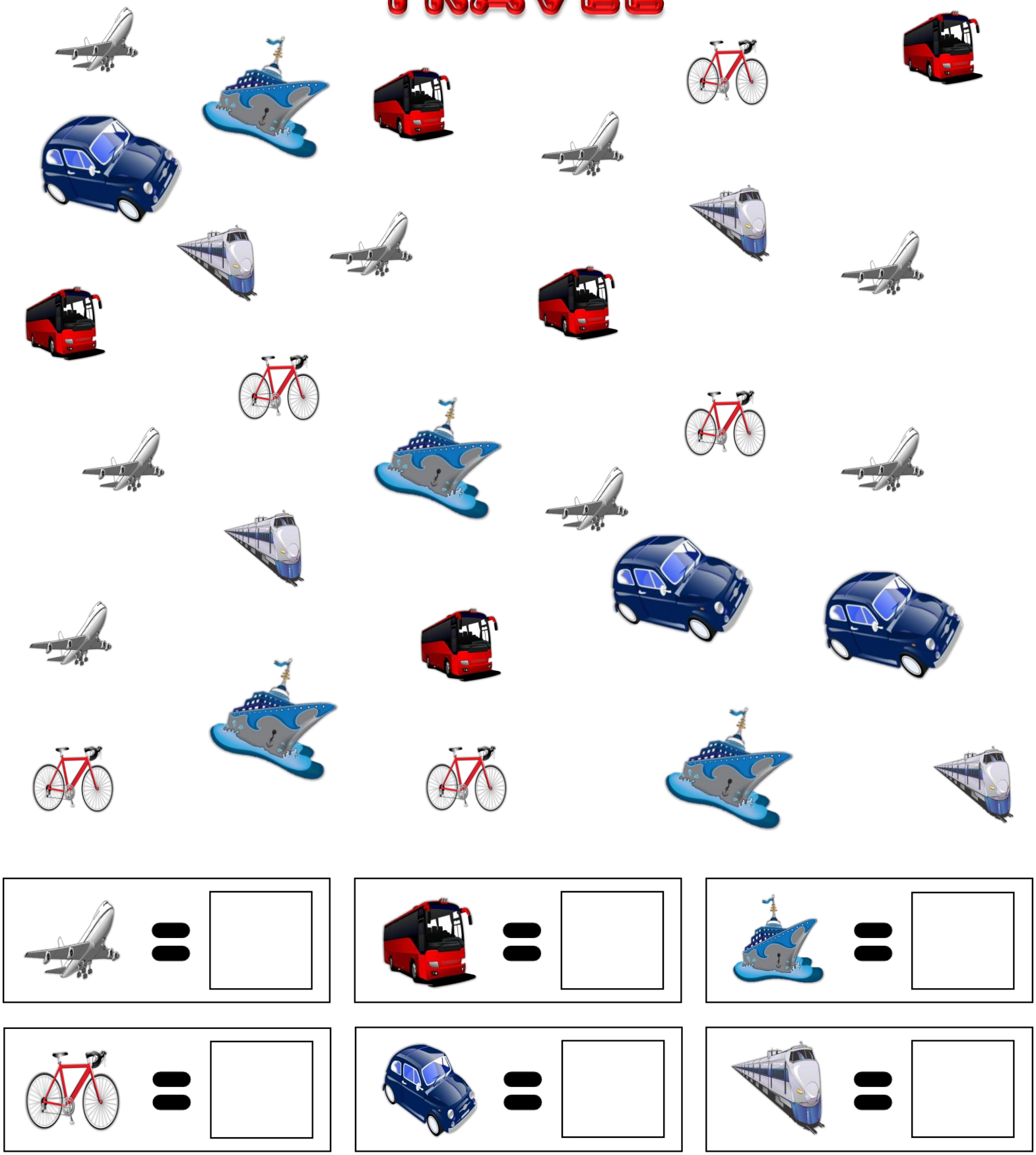

How many of each travel object is in the picture?

TRAVEL

ESL KIDZ Copyright © 2015. All rights reserved.
www.eslkidz.com

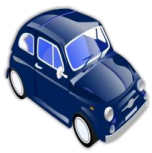

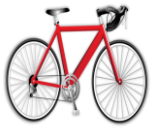

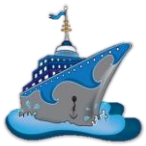

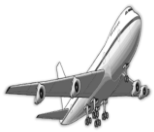

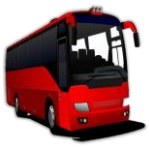

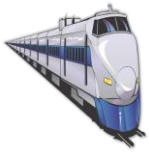

Draw the number of travel objects in the box

TRAVEL

ESL KIDZ Copyright © 2015. All rights reserved.
www.eslkidz.com